SILLABE E DISEGNI

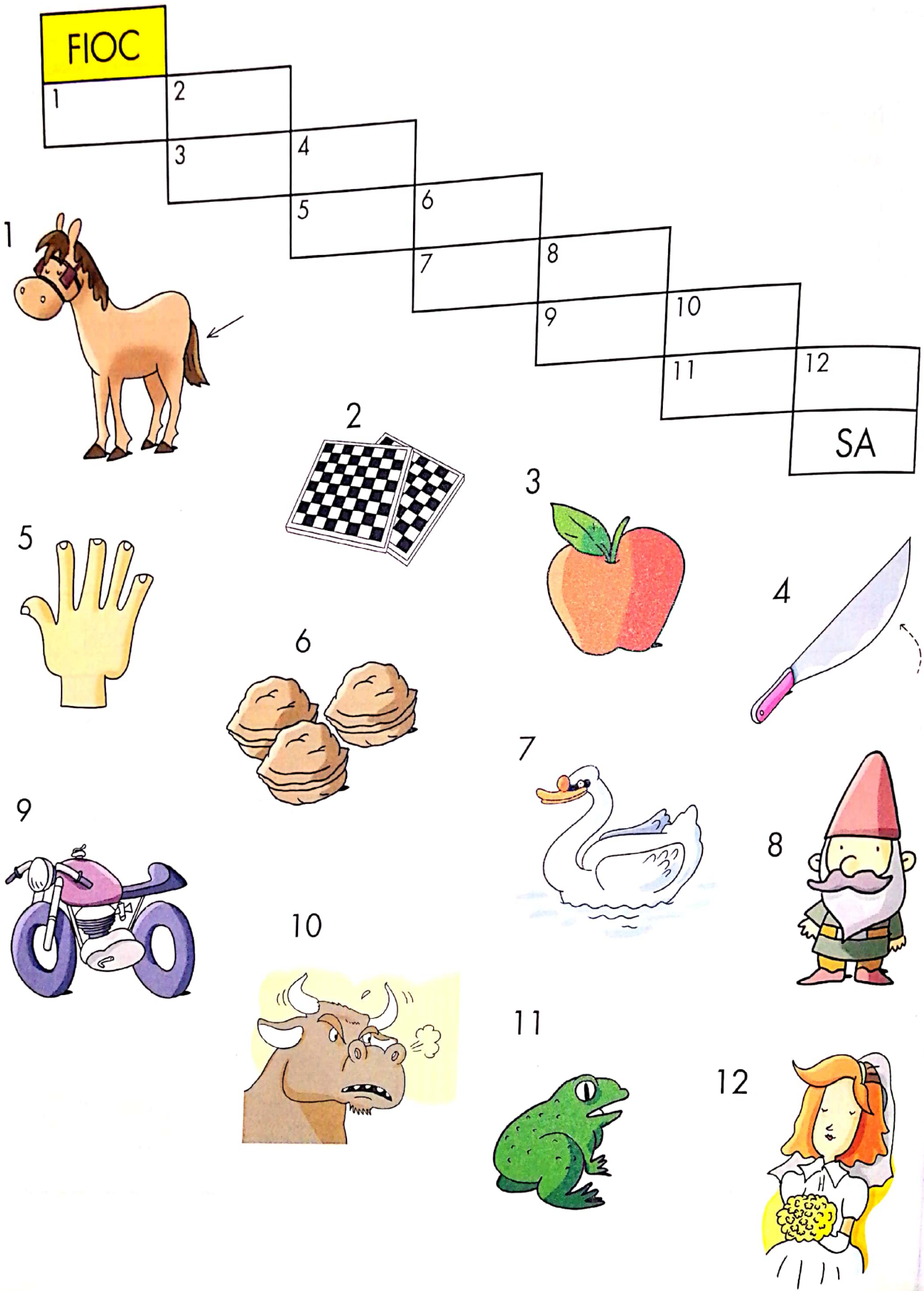

Inserisci nella "scala sillabica" le parole illustrate.

Scanned with CamScanner

Inserisci nella "scala sillabica" le parole illustrate. Attenzione: mancano due illustrazioni.

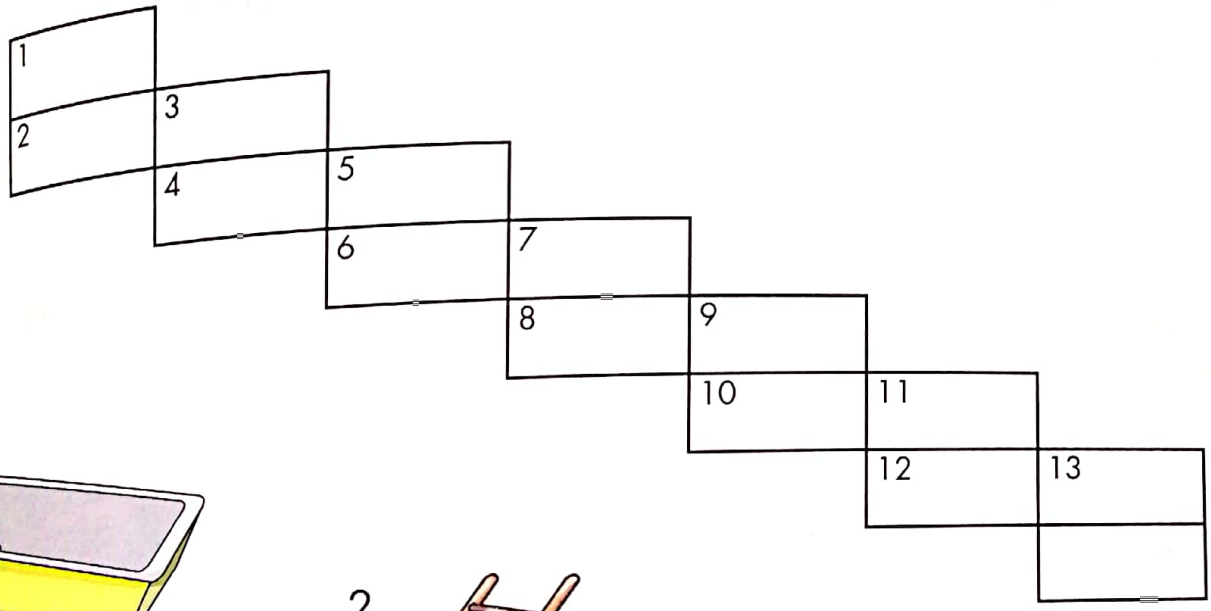

1

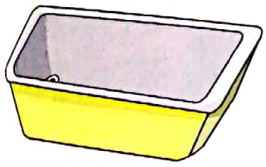

2

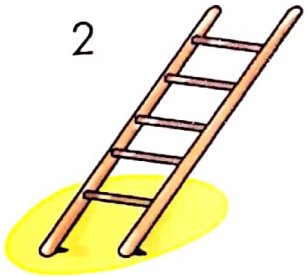

4

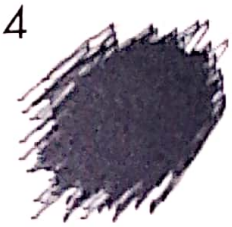

6

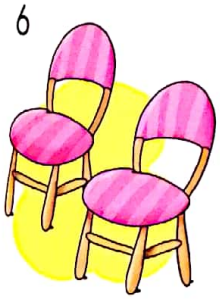

5

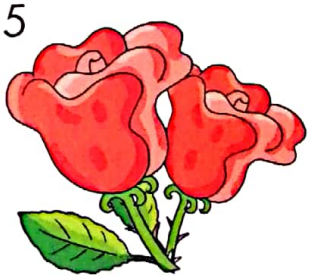

7

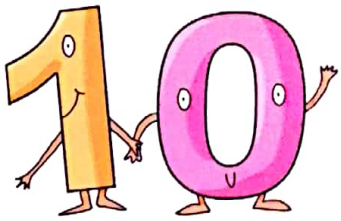

8

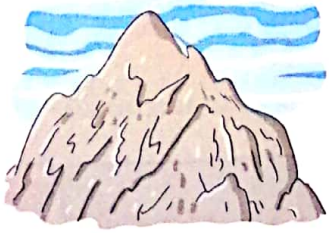

10

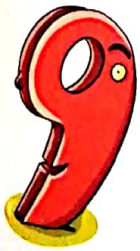

9

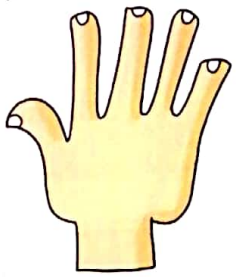

11

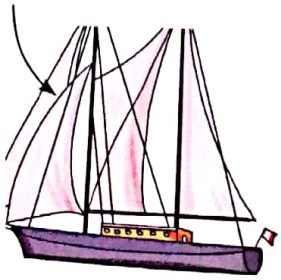

13

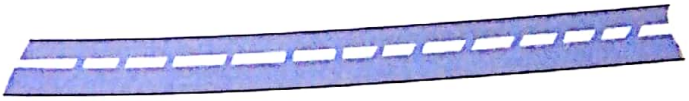

Scanned with CamScanner

NUMERI DA SCOPRIRE

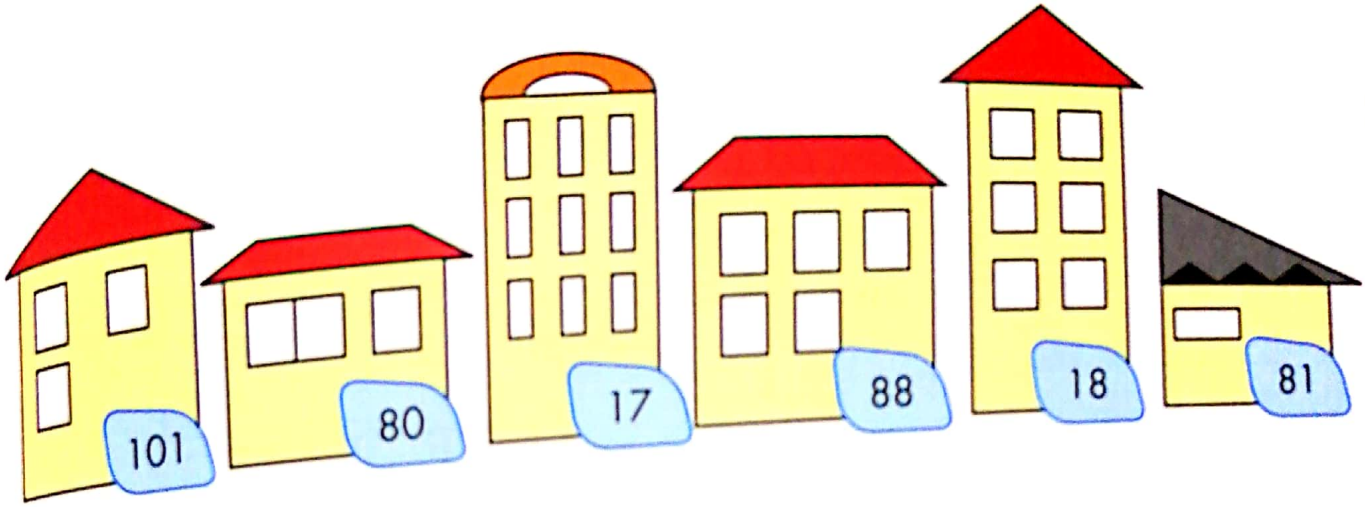

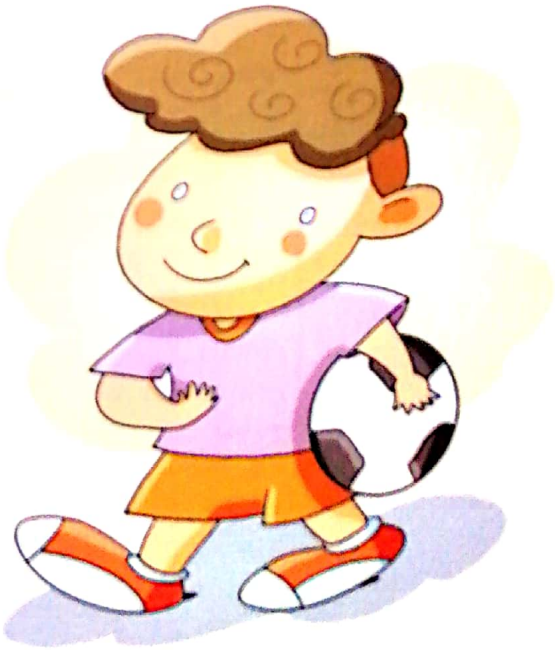

Segui gli indizi per scoprire qual è la casa di Giacomo.

La casa di Giacomo ha:

- il numero con la cifra 1 → ....
- il numero che ha la cifra 8 → ....
- il numero < 80 → .....

Scanned with CamScanner

ROMPICAPO CON I NUMERI

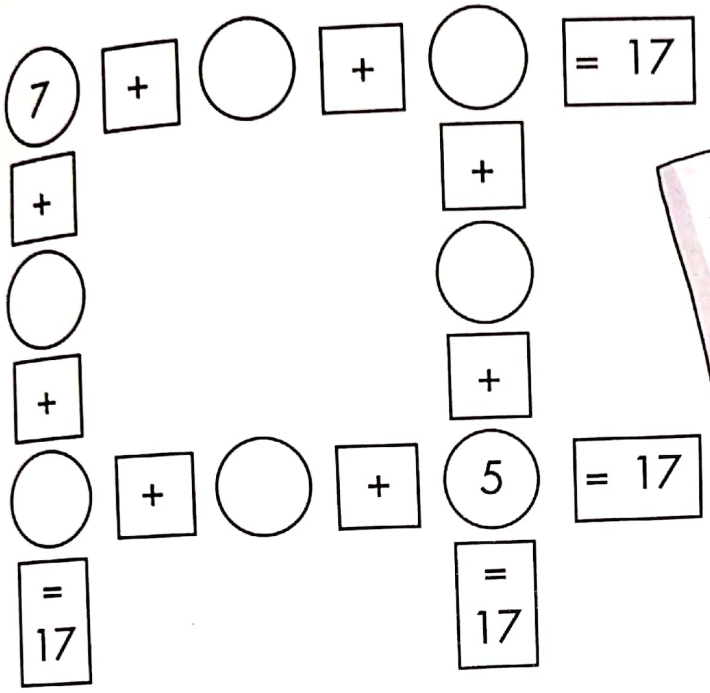

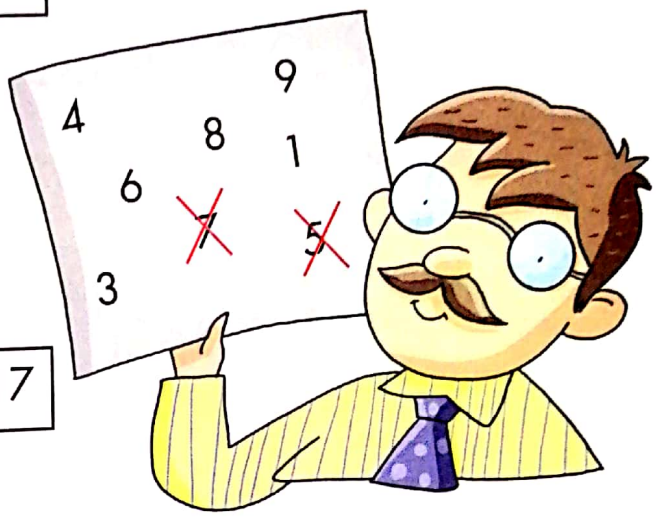

Scrivi nei cerchi i numeri suggeriti dal maestro in modo che il risultato delle somme in orizzontale e in verticale sia sempre 17.

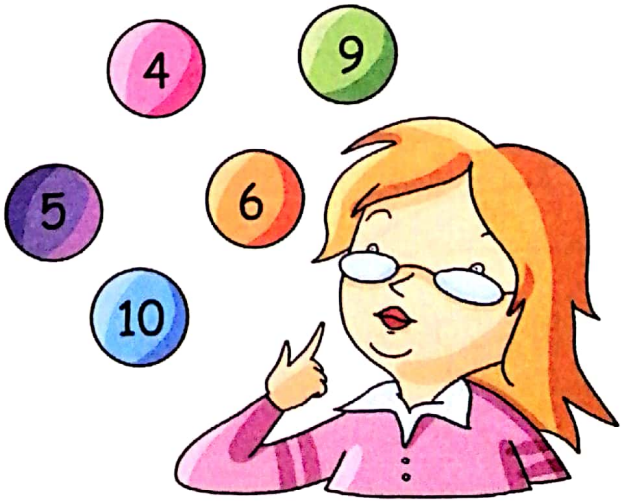

Aiuta la maestra a sistemare le palline dei birilli nella scatola in modo che in ogni fila orizzontale, verticale e diagonale il risultato sia sempre 24.

11		
	8	
7	12	

Scanned with CamScanner

NUMERI E LOGICA

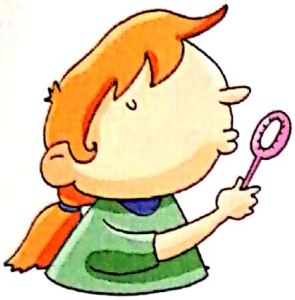

Rifletti, poi inserisci il numero necessario per rispettare la sequenza.

160 80 40 20 ?

Spiega il ragionamento che ti ha portato a completare la sequenza.

.....

.....

.....

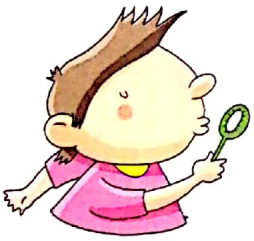

Rifletti, poi inserisci il numero necessario per rispettare la sequenza.

30 29 27 24 20 15 9 ?

Spiega il ragionamento che ti ha portato a completare la sequenza.

.....

.....

.....

Scanned with CamScanner

SCHEMI... LOGICI

Inserisci nello schema i numeri scritti sui foglietti in modo che sommandoli in orizzontale, verticale e diagonale il risultato sia sempre 15.

	5	

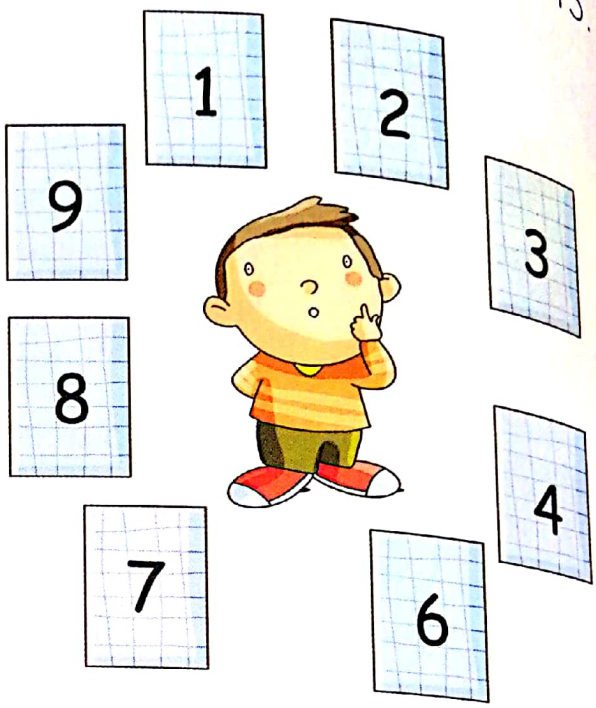

Inserisci nella cornice i simboli matematici necessari per rendere esatte le operazioni.

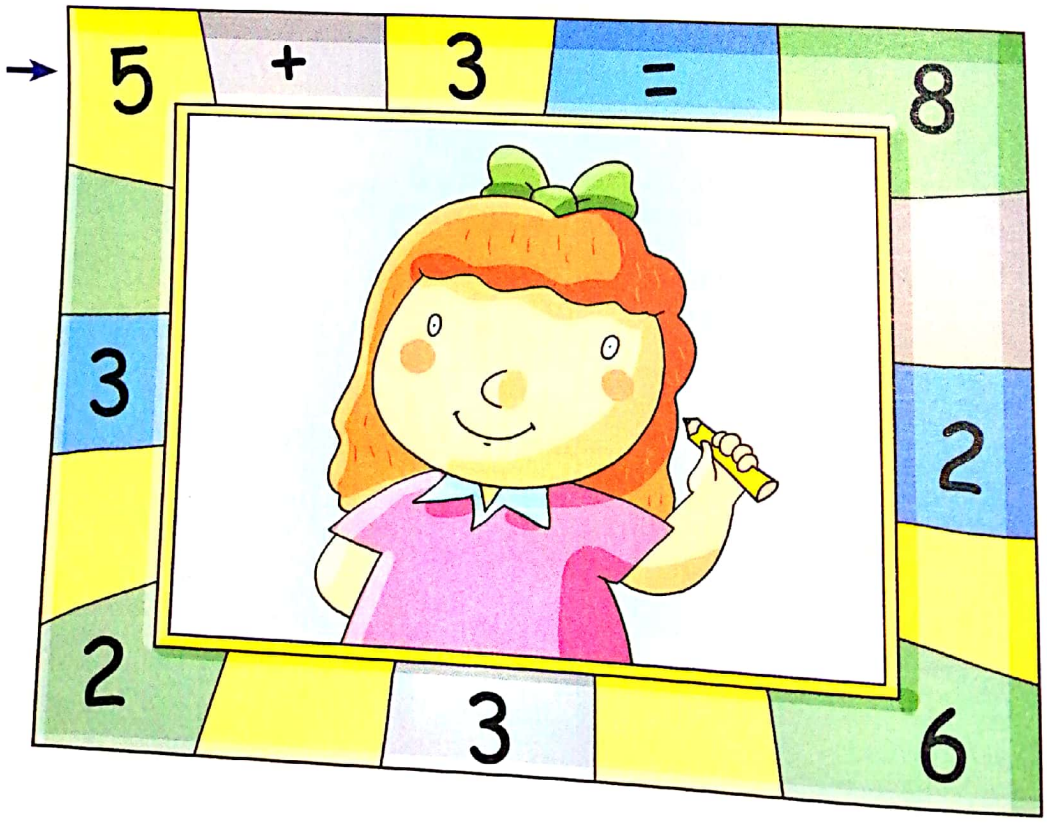

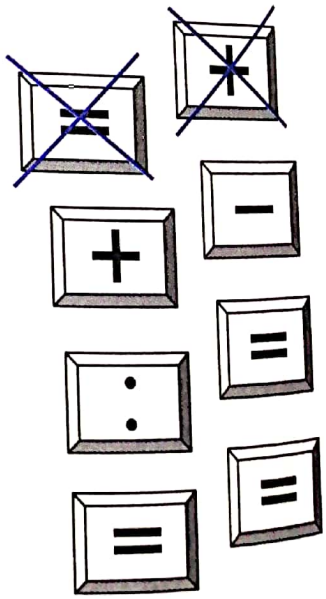

Scanned with CamScanner

SERIE DI NUMERI

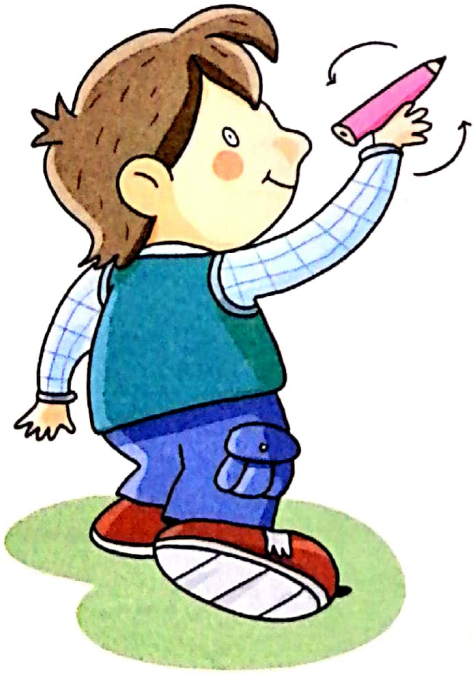

Completa le tre serie numeriche di ogni schema in modo che la somma dei numeri aggiunti sia 10.

12	10	8	6	.....
5	4	3	2	.....
13	11	9	7	.....
				10

15	12	9	6	.....
9	7	5	3	.....
30	24	18	12	.....
				10

Scanned with CamScanner

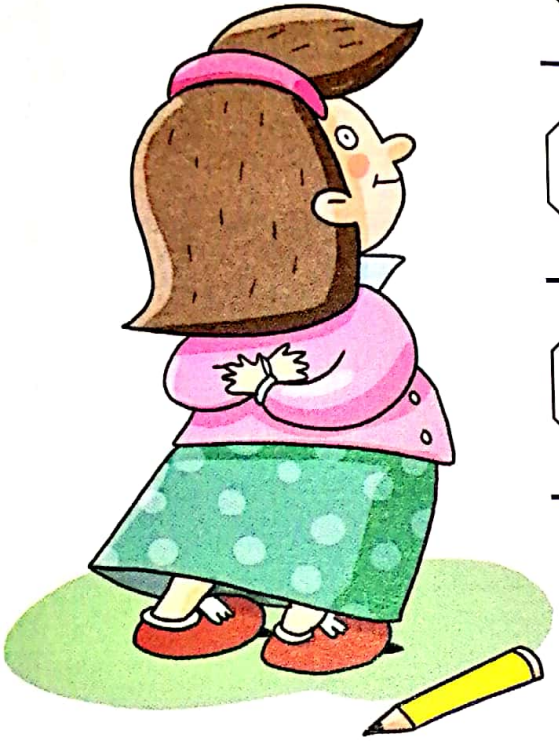

Completa le tre serie numeriche di ogni schema in modo che la somma dei numeri aggiunti sia 50.

5	4	3	2	.....
3	6	9	12	.....
18	22	26	30	.....
				50

50	40	30	20	.....
35	30	25	20	.....
17	19	21	23	.....
				50

Scanned with CamScanner